<u>Combien de carrés de chocolat ?</u> 38 x 15

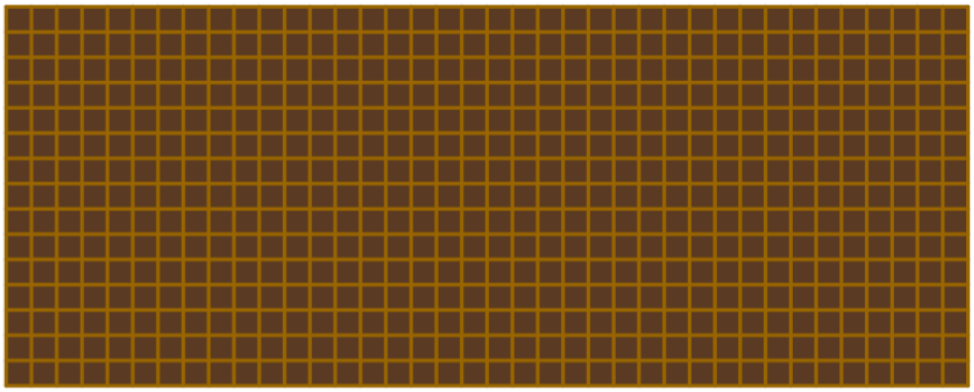

Une solution :

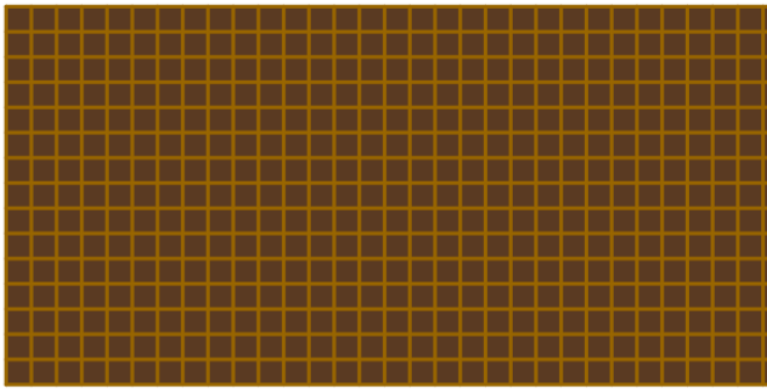

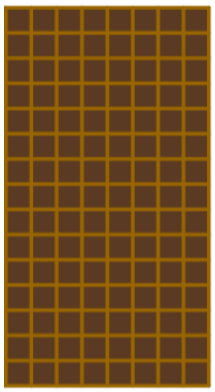

30 x 15 **+ 8 x 15**

Une autre solution :

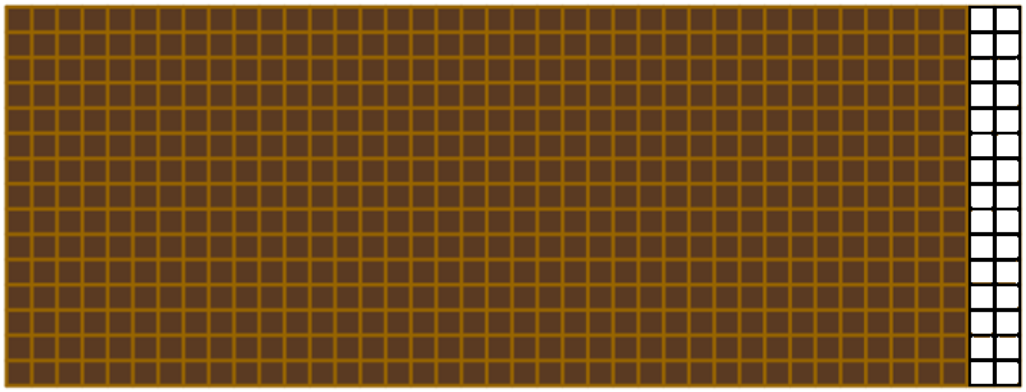

40 x 15 – 2 x15

Il y a 570 carrés de chocolat.

Mais aussi une troisième solution :

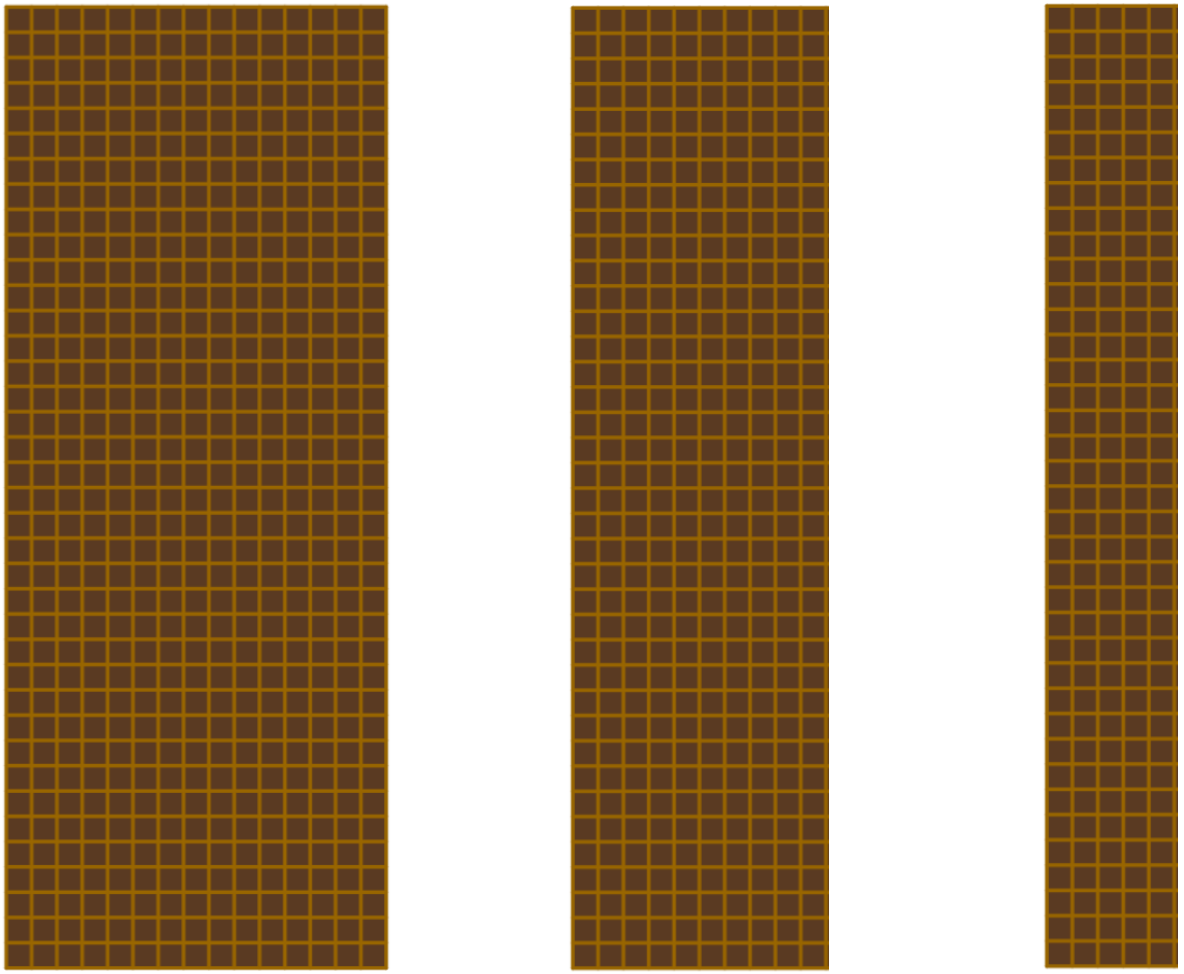

15x38 = 10x38 + 5x38

Il y a 570 carrés de chocolat.