數學科　工作紙　圖形拼砌(一)

姓名：_____(　　)　班別：_____　日期：_____

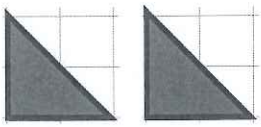

利用 2 個相同等腰直角三角形，可以拼砌出甚麼圖形?

把結果記錄在下面的方格紙上，並在____寫出拼砌後的圖形名稱。

(1) _____形

(2) _____形

(3) _____形

(4) _____形

數學科　工作紙　圖形拼砌(二)

姓名：_____(　　)　班別：_____　日期：_____

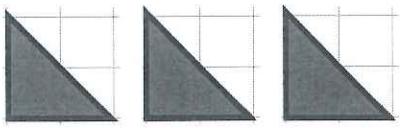

利用 3 個相同等腰直角三角形，可以拼砌出甚麼圖形?

把結果記錄在下面的方格紙上，並在____寫出拼砌後的圖形名稱。

(1)　_____形

(2)　_____形

(3)　_____形

(4)　_____形

(5) _____形

(6) _____形

(7) _____形

(8) _____形

(9) _____形

(10) _____形